INDIAN SCHOOL AL WADI AL KABIR

Class: VI	**Department: Social Science**	**Sub: Geography**
Bridge Course	**Topic: Globe**	**Year: 2025-26**

I	**Observe the picture and answer the questions: -**
1	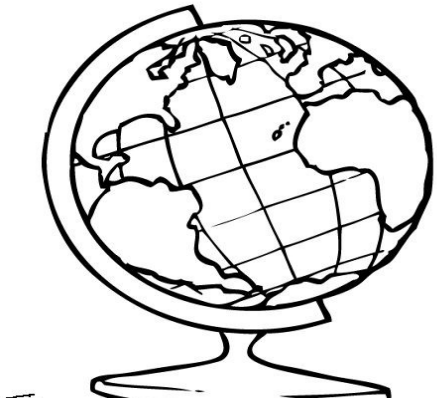 Identify the picture
2	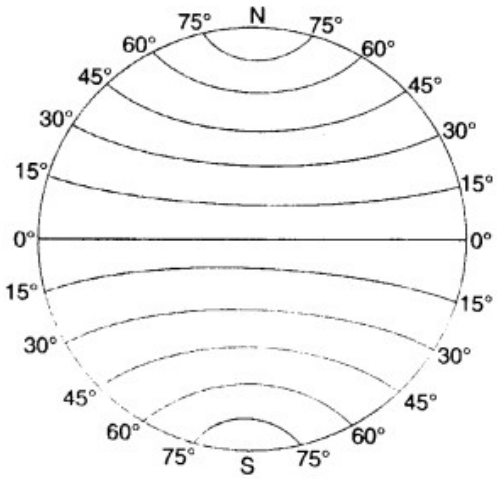 Identify the picture

3	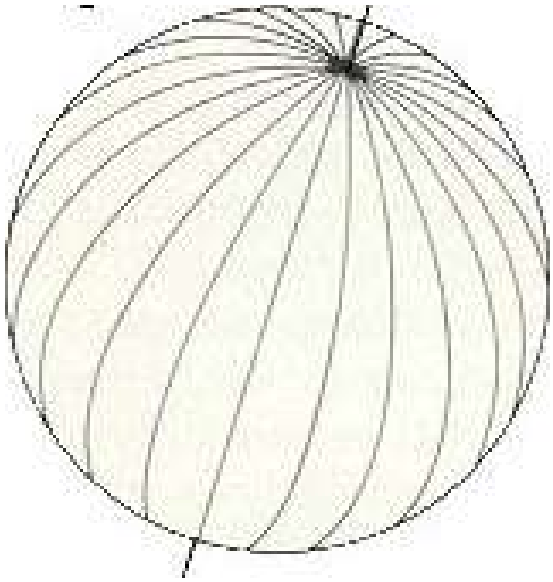 Identify the picture
4	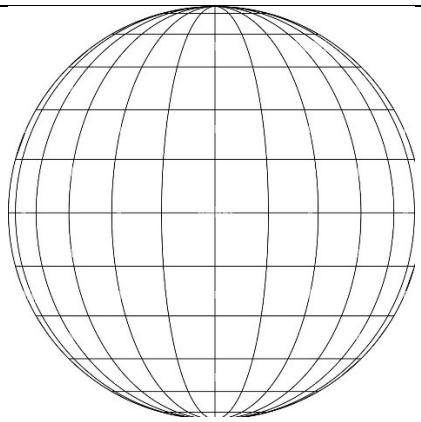 The intersecting lines forming boxes on the globe is known as _____
II	**Answer the following question in one or two sentences : -**
1	**Name the two poles on the Globe.**
2	**Name the line that divides the earth in two equal halves.**
3	**What is a Globe?**
4	**Name the two hemispheres the equator divides the Earth into.**
5	**Name the 0 degree longtitude**